Àrea Rectangles nº 3

Mesura els costats dels rectangles i calcula el seu perímetre.

1

2

3

4

5

6

7

8

9