Escriu si els punts **R** i **V** es troben dintre o fora d'aquestes cordes.

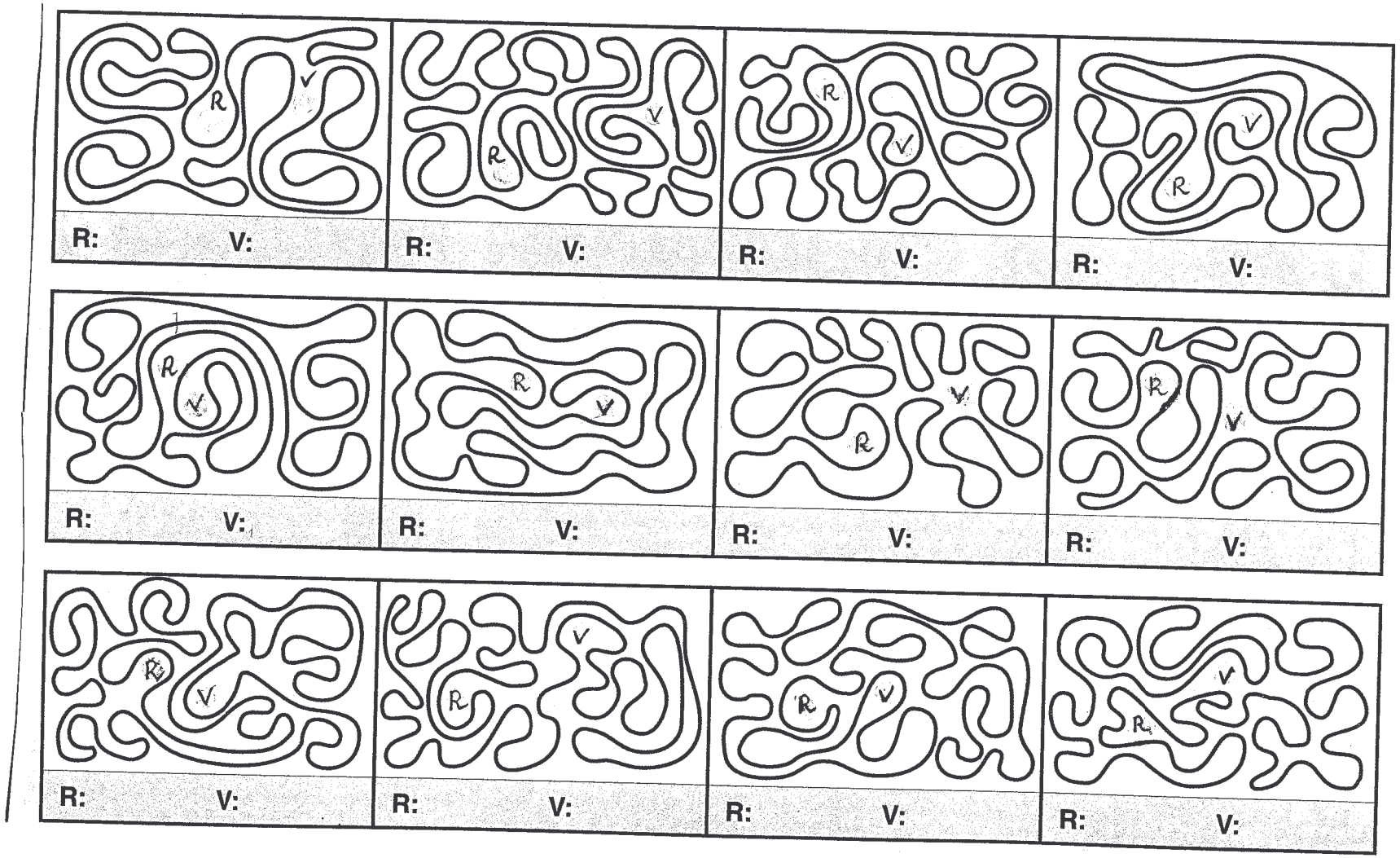